Mystery Money Grid

Can you work out what the missing coins are?

	£0.13	£0.16	£0.20	£0.15	£0.16	£0.09
£0.10		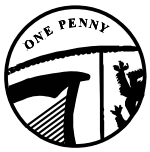	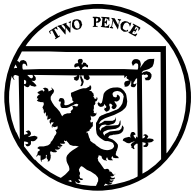	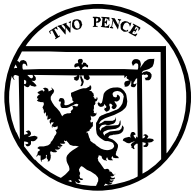	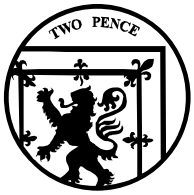	
£0.17	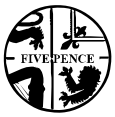		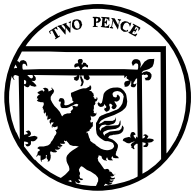		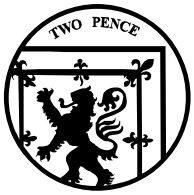	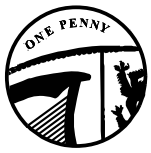
£0.13	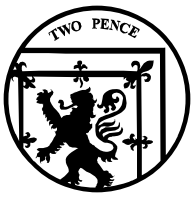	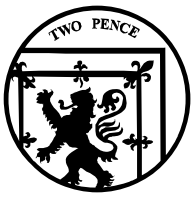	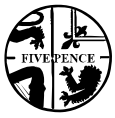			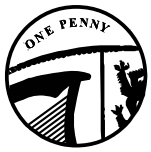
£0.16	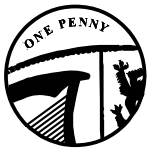			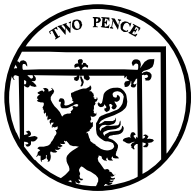	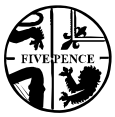	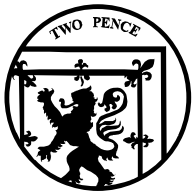
£0.21	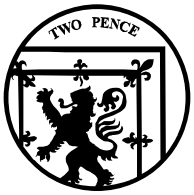		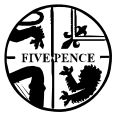		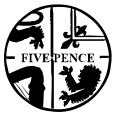	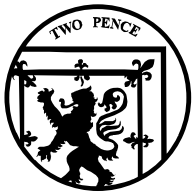
£0.12	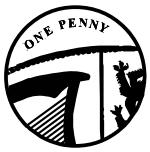	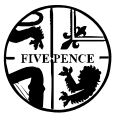	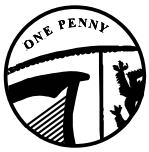			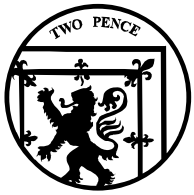

interactiveResources
www.interactive-resources.co.uk