Mystery Money Grid

Can you work out what the missing coins are?

	£0.26	£0.32	£0.28	£0.25	£0.34	£0.29
£0.30	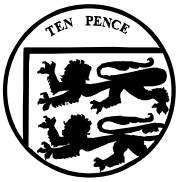	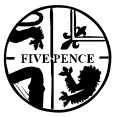	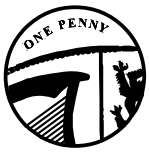		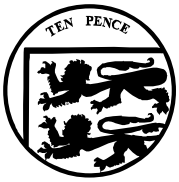	
£0.31	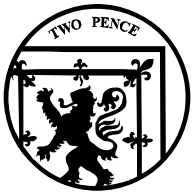	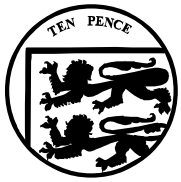			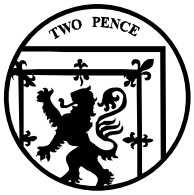	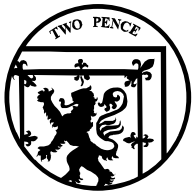
£0.23	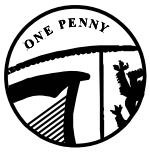		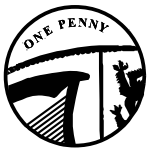	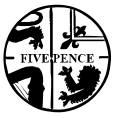		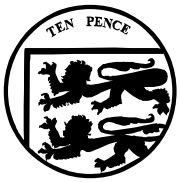
£0.34	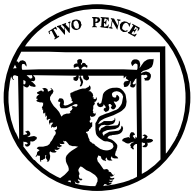			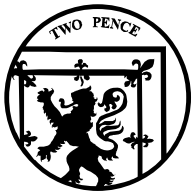	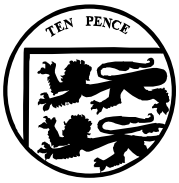	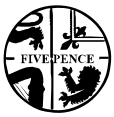
£0.27			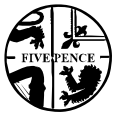	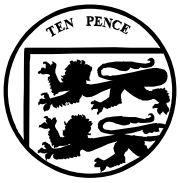	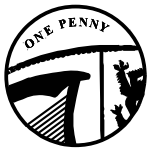	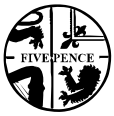
£0.29	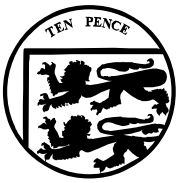	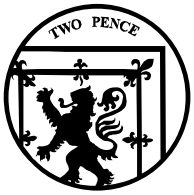		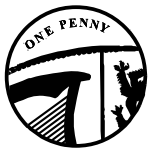		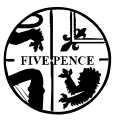

interactiveResources
www.interactive-resources.co.uk