Mystery Money Grid

Can you work out what the missing coins are?

	£0.45	£0.24	£0.42	£0.39	£0.15	£0.26
£0.36	FIVE PENCE		TEN PENCE		FIVE PENCE	FIVE PENCE
£0.30	TEN PENCE	FIVE PENCE			TWO PENCE	TEN PENCE
£0.25	FIVE PENCE			FIVE PENCE	ONE PENNY	TWO PENCE
£0.34	TEN PENCE	TEN PENCE			ONE PENNY	TWO PENCE
£0.29		ONE PENNY	TEN PENCE	TWO PENCE	ONE PENNY	
£0.37		FIVE PENCE	TEN PENCE	TEN PENCE		TWO PENCE

interactiveResources
www.interactive-resources.co.uk