Mystery Money Grid

Can you work out what the missing coins are?

	£0.13	£0.37	£0.35	£0.41	£0.39	£0.15
£0.30	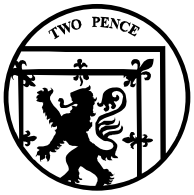	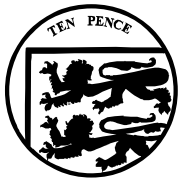	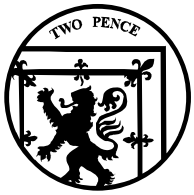	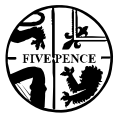		
£0.30		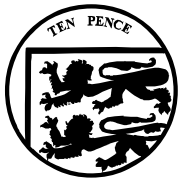		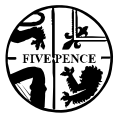	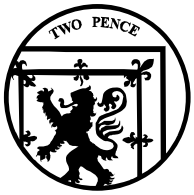	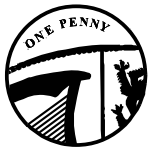
£0.38	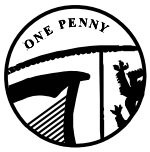		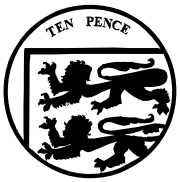	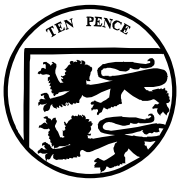		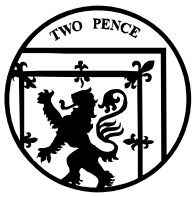
£0.36	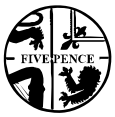		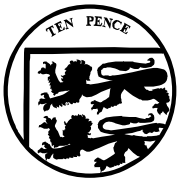	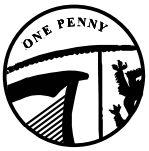		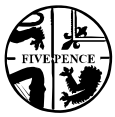
£0.20	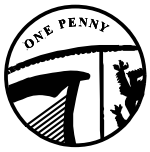		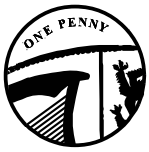		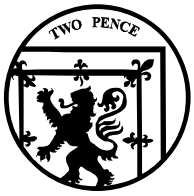	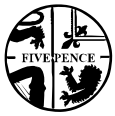
£0.26	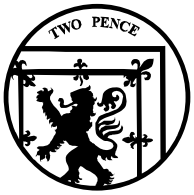	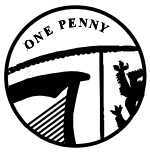		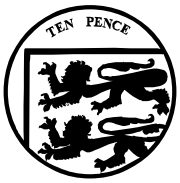		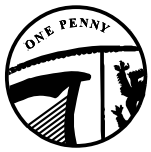

interactiveResources
www.interactive-resources.co.uk